Maths Homework - 2D Shapes

The children need to know the following 2D shapes and their properties.

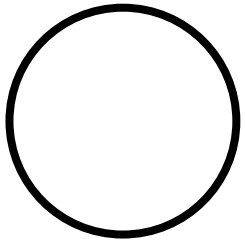 Circle 1 curved side 0 corners	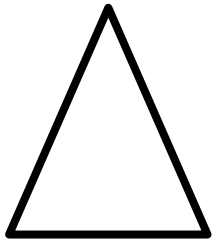 Triangle 3 sides 3 corners
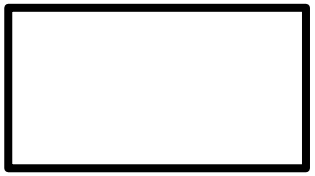 Oblong Rectangle 4 sides 4 right angled corners	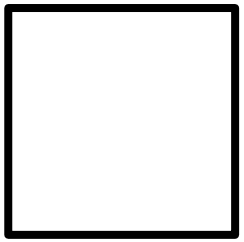 Square Rectangle 4 sides (same length) 4 right angled corners
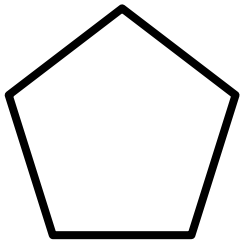 Pentagon 5 sides 5 corners	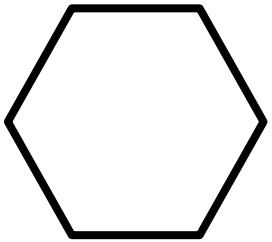 Hexagon 6 sides 6 corners

Maths Homework - 2D Shapes

The children need to know the following 2D shapes and their properties.

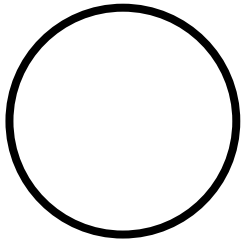 Circle 1 curved side 0 corners	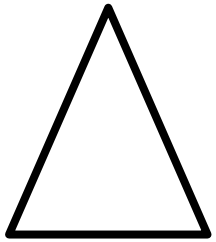 Triangle 3 sides 3 corners
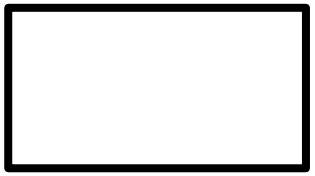 Oblong Rectangle 4 sides 4 right angled corners	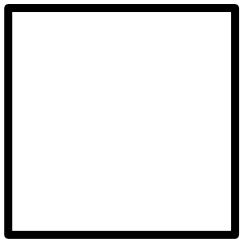 Square Rectangle 4 sides (same length) 4 right angled corners
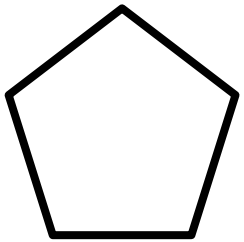 Pentagon 5 sides 5 corners	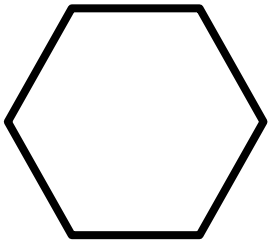 Hexagon 6 sides 6 corners